Animal subtraction!

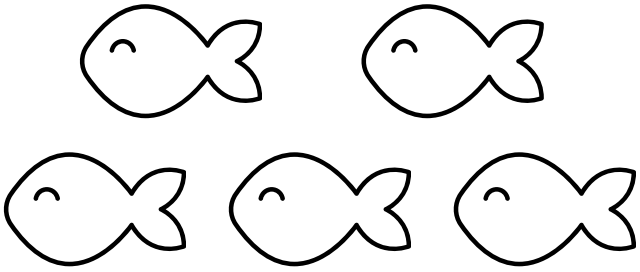

Cross out the numbers of animals to be subtracted and write the answers on the line.

5 - 2 = ____

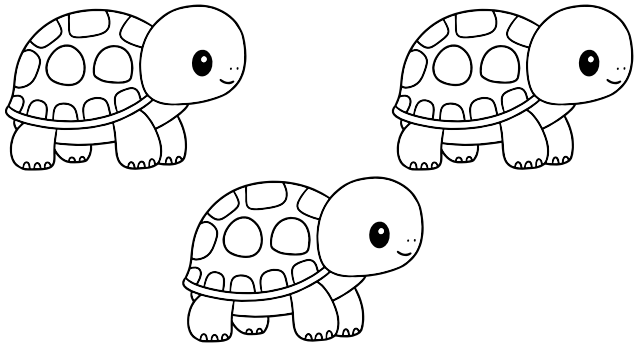

3 - 1 = ____

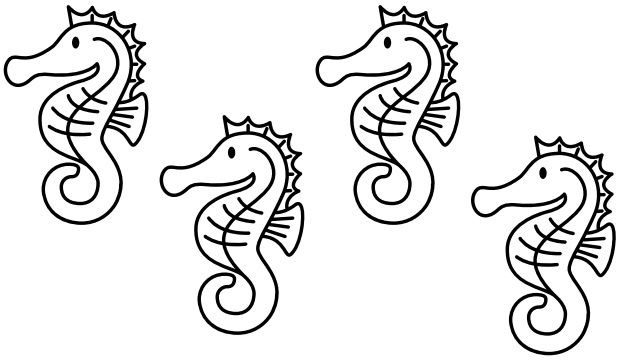

4 - 2 = ____

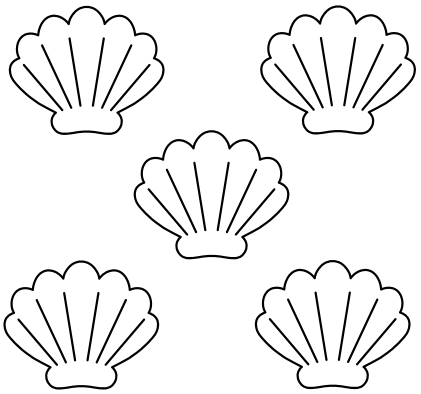

5 - 5 = ____

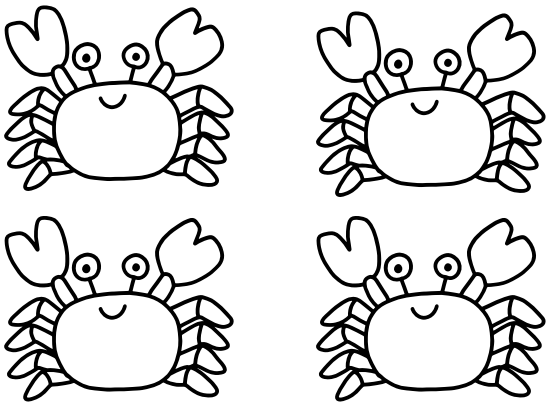

4 - 3 = ____

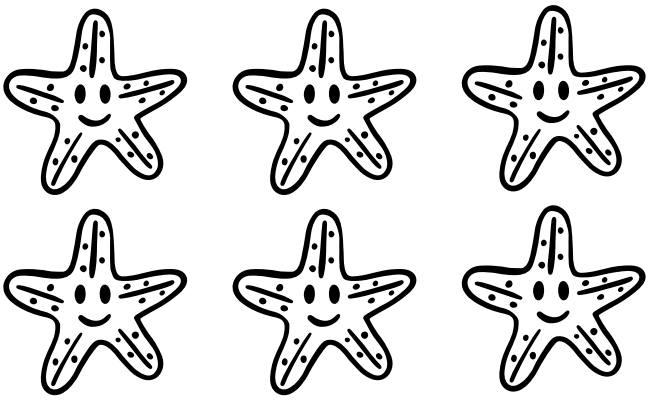

6 - 3 = ____

Kitty Paintings