Count the group and solve the addition problem!

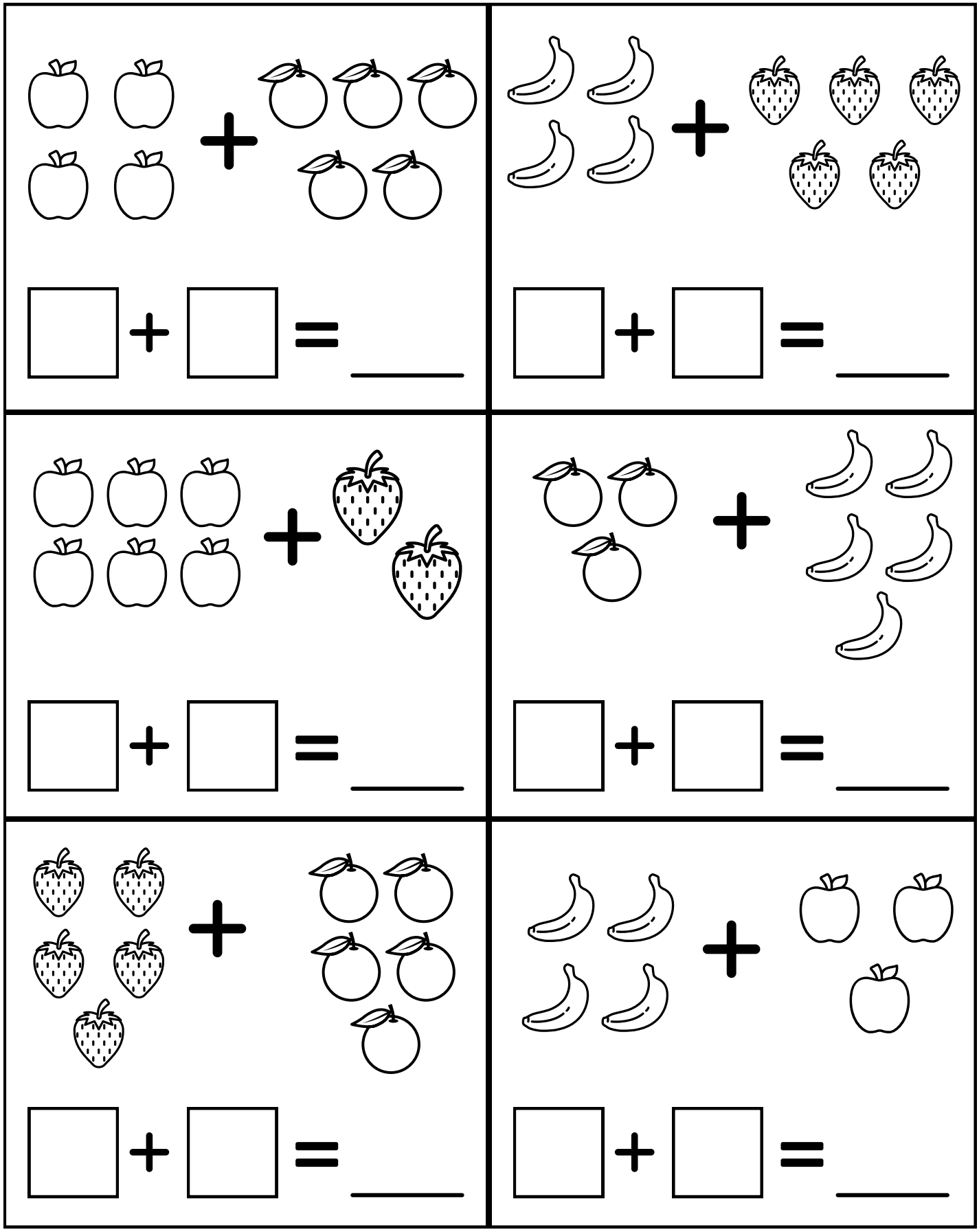

Kitty Paintings